Space Shuttle Advanced

Score: /4

Name:_____

Only 1 of the 3 answers under each card is correct.
Follow the instructions and
put a circle around each correct answer.

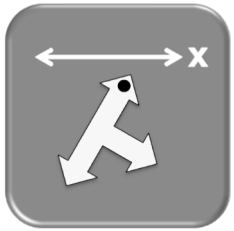

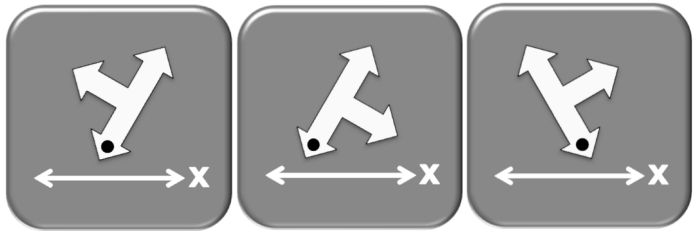

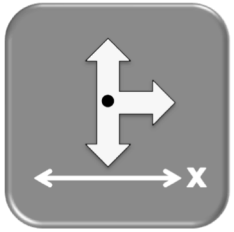

REFLECT across the x-axis
and ROTATE 60° clockwise

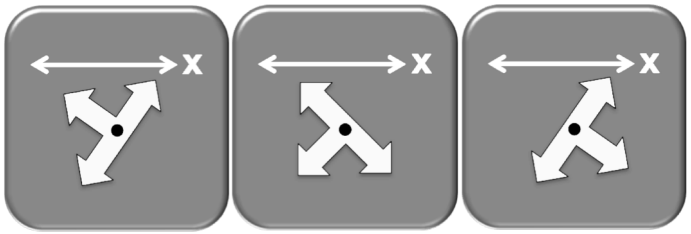

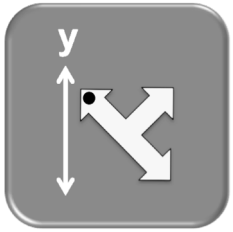

REFLECT across the x-axis
and ROTATE 135° clockwise

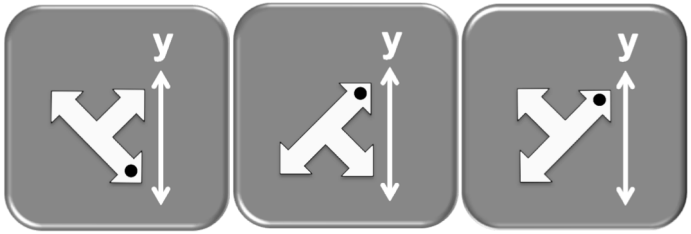

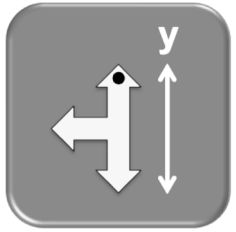

REFLECT across the y-axis
and ROTATE 270° anticlockwise

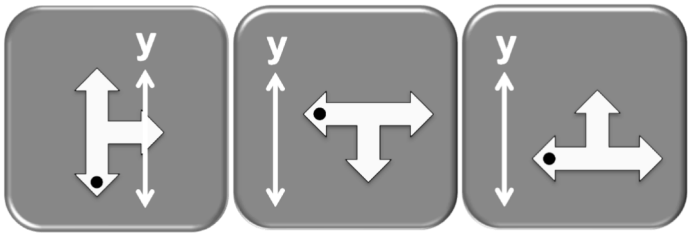

REFLECT across the y-axis
and ROTATE 270° clockwise

Copyright © 2021. THE SUPER CHALLENGE ™ All Rights Reserved.