Spending Money England

Score: /12

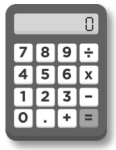

You are on holiday and only buy discounted items.
Calculate how much you paid for each item,
after the discount is applied.
Write down how you calculated each one.
(Complete this worksheet as you play the game.)

Name:_____

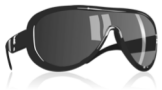

£29.50 less 10%

= _____
= _____
£_____

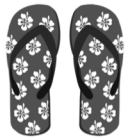

£15 less 25%

= _____
= _____
£_____

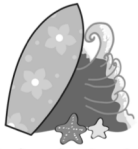

£39.90 less 50%

= _____
= _____
£_____

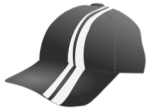

£14.50 less 10%

= _____
= _____
£_____

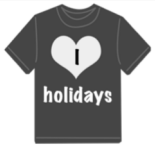

£29 less 50%

= _____
= _____
£_____

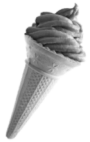

£6.50 less 10%

= _____
= _____
£_____

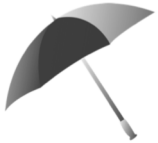

£12.40 less 25%

= _____
= _____
£_____

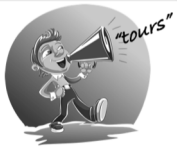

£59.80 less 50%

= _____
= _____
£_____

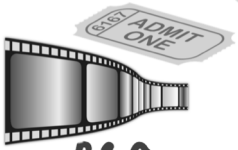

£16 less 25%

= _____
= _____
£_____

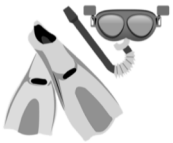

£45 less 50%

= _____
= _____
£_____

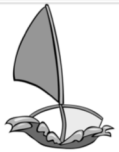

£39 less 10%

= _____
= _____
£_____

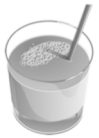

£4.80 less 25%

= _____
= _____
£_____

Copyright © 2021. THE SUPER CHALLENGE ™ All Rights Reserved.