# Tell The Time Standard

Score: /6

Name:_____

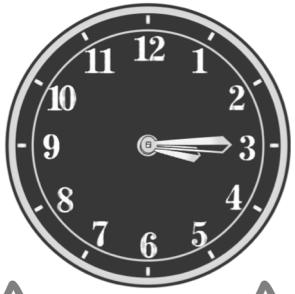

There are 2 different times written under each clock.
Only one of them is correct.
Put a circle around each correct answer.

A quarter past three

A quarter past four

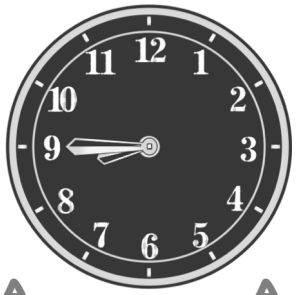

A quarter to nine

A quarter to eight

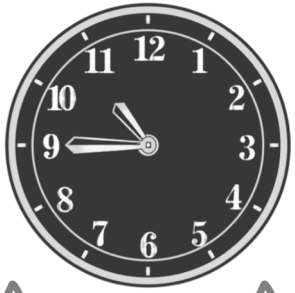

A quarter past ten

A quarter to eleven

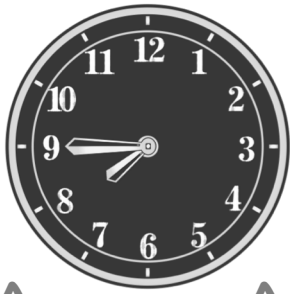

A quarter to eight

A quarter to seven

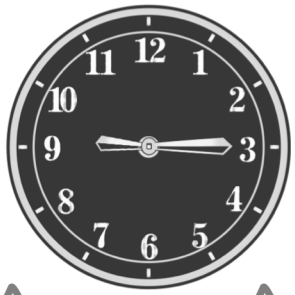

A quarter to three

A quarter past nine

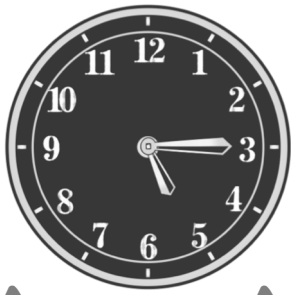

A quarter to six

A quarter past five

Copyright © 2021. THE SUPER CHALLENGE ™ All Rights Reserved.