Odds and Evens

Score A: /5

Score B: /6

Name:_____

Which of these numbers are ODD?
Write them down.

56 62 63 72 81 90 99 106 47 48 51 54

_____

_____

_____

Which of these numbers are EVEN?
Write them down.

905 2984 4141 5092 6528 7213 8637 9864 558 676 773 801

_____

_____

_____

Copyright © 2021. THE SUPER CHALLENGE ™ All Rights Reserved.