Mushrooms Standard

Score: /7

Name:_____

Use the TABLE to add up the TOTAL number of mushrooms in each example.
Write your answers under each one.

TABLE

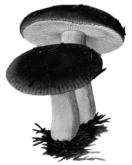
= 10

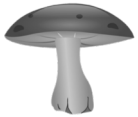
= 5

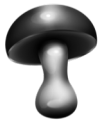
= 2

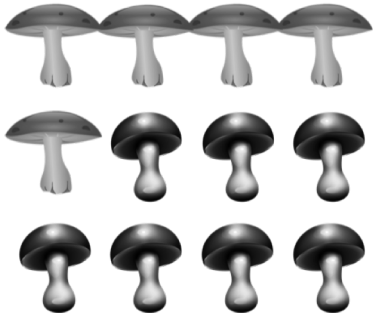

_____
_____
_____
=_____

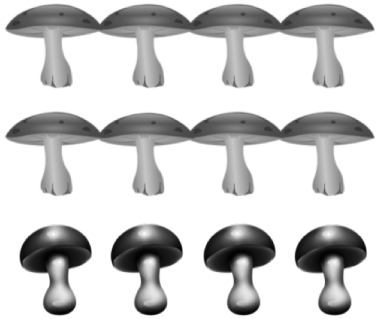

_____
_____
_____
=_____

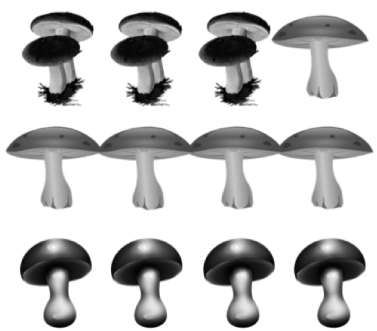

_____
_____
_____
=_____

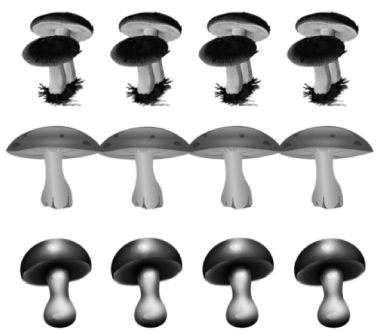

_____
_____
_____
=_____

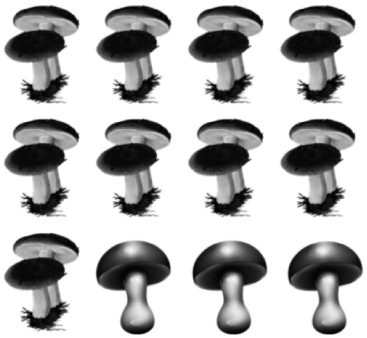

_____
_____
_____
=_____

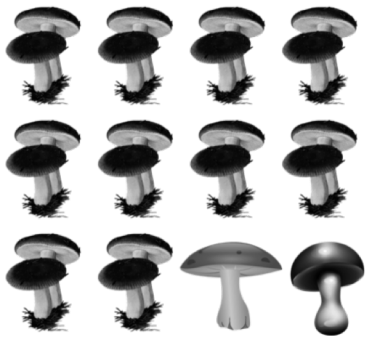

_____
_____
_____
=_____

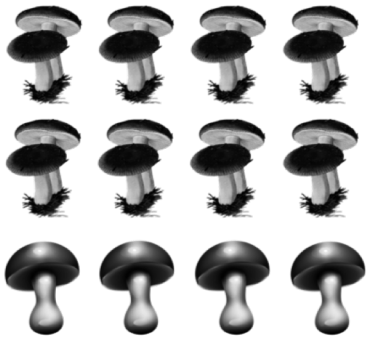

_____
_____
_____
=_____

Copyright © 2023. THE SUPER CHALLENGE ™ All Rights Reserved.