The Forest

Score: /6

Name:_____

(Adult to read instructions out loud.)

How many leaves are on each branch?
Put a circle around the correct number.

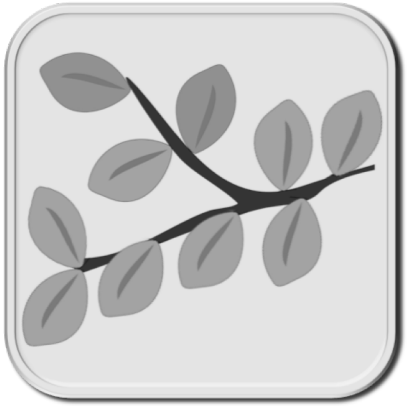

10 11

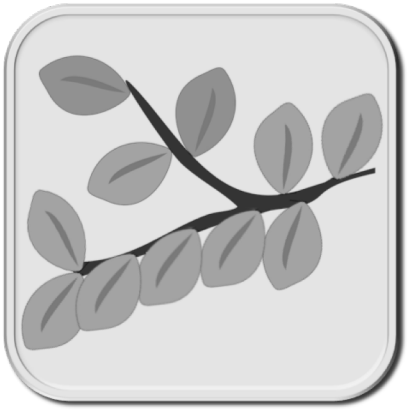

10 11

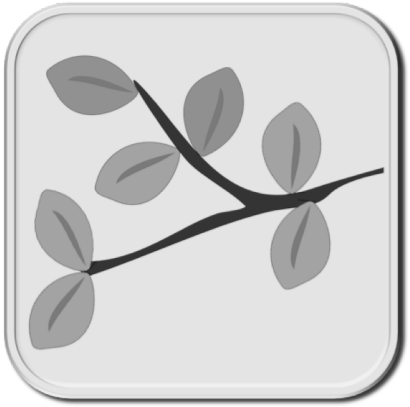

6 7

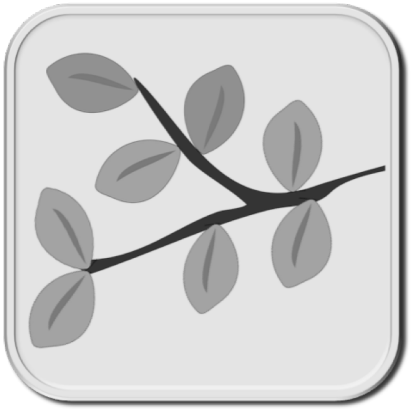

8 9

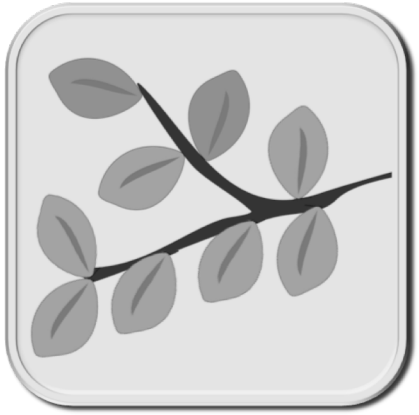

8 9

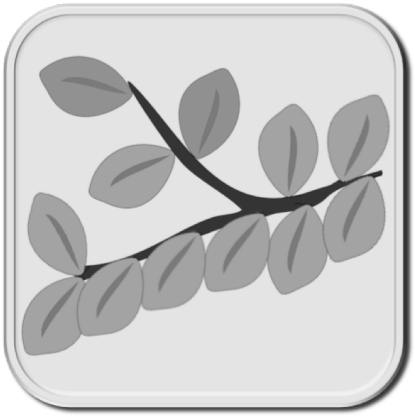

12 13

Copyright © 2021. THE SUPER CHALLENGE ™ All Rights Reserved.